Number Ten's Missing Numbers Activity

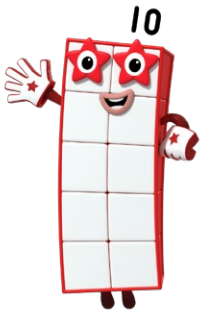

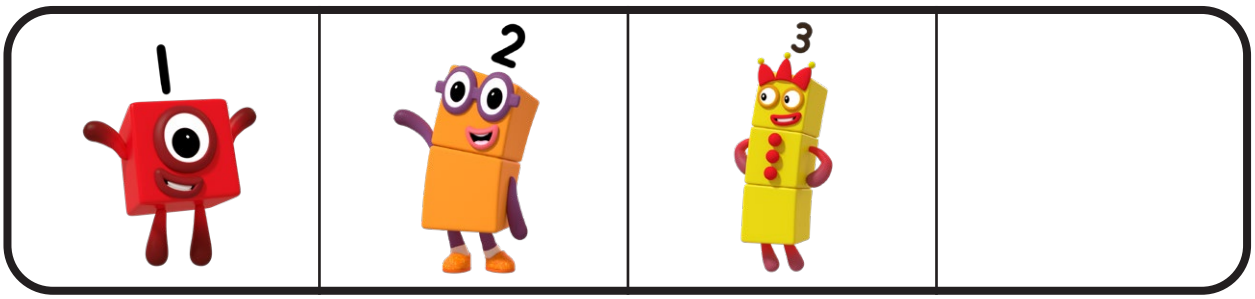

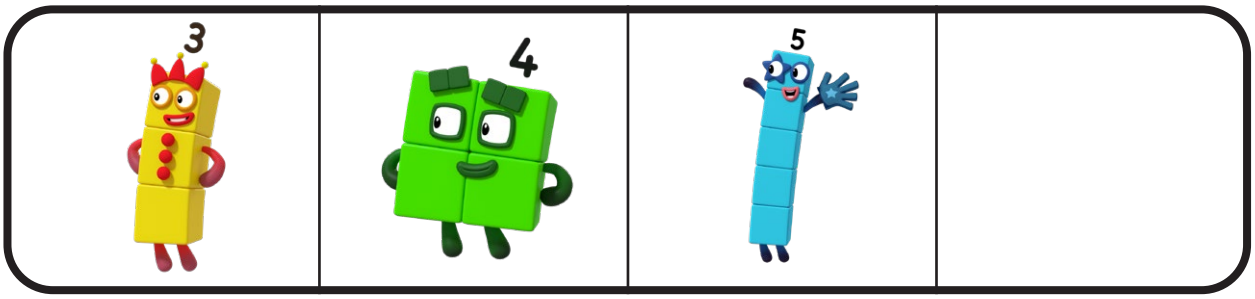

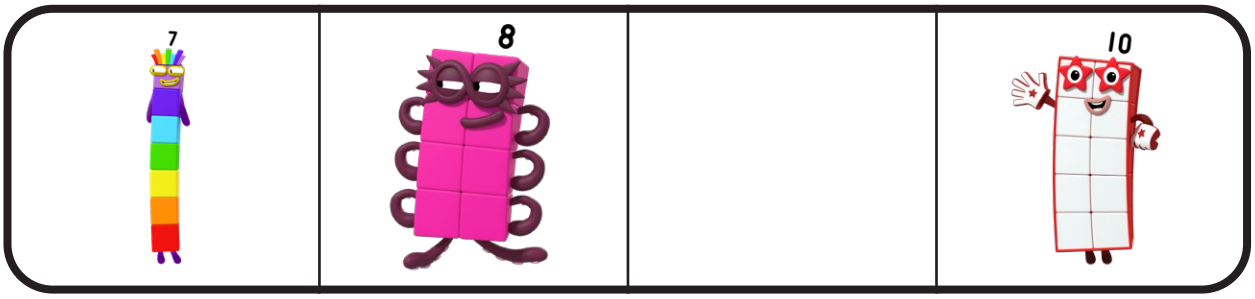

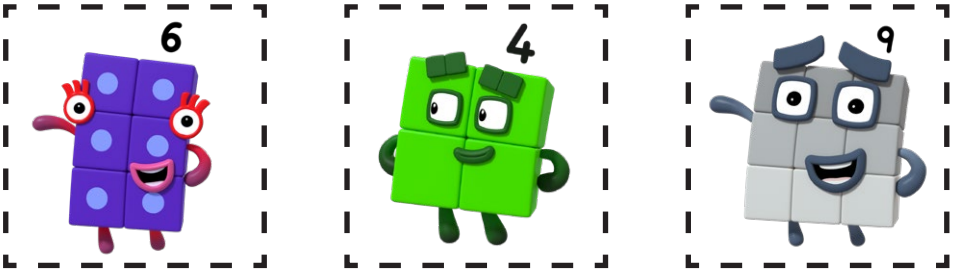

Say the numbers in the sequence. Can you work out the missing number? Stick the correct Numberblock in the sequence.

Looking for more Numberblocks Fun? Go to www.numberblocks.tv

visit twinkl.com

© 2020 Alphablocks Ltd. All rights reserved.

Number Ten's Missing Numbers Activity

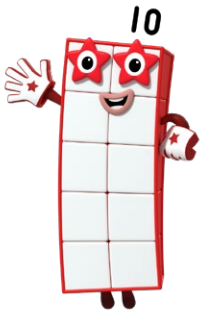

Say the numbers in the sequence. Can you work out the missing numbers? Stick the correct Numberblocks in the sequence.

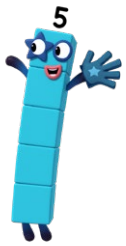		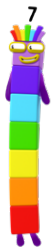	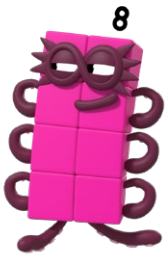

	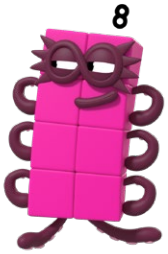	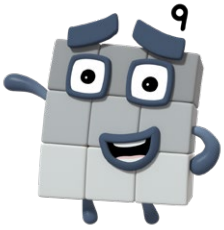	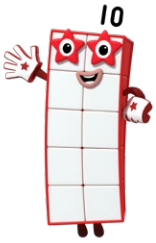

	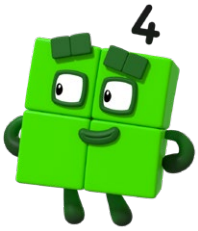		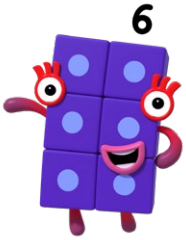

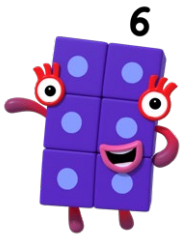

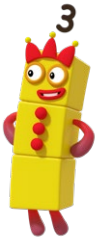

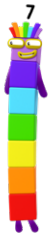

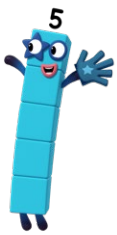

Looking for more Numberblocks Fun? Go to www.numberblocks.tv

visit twinkl.com

© 2020 Alphablocks Ltd. All rights reserved.